Geologic Time Activity

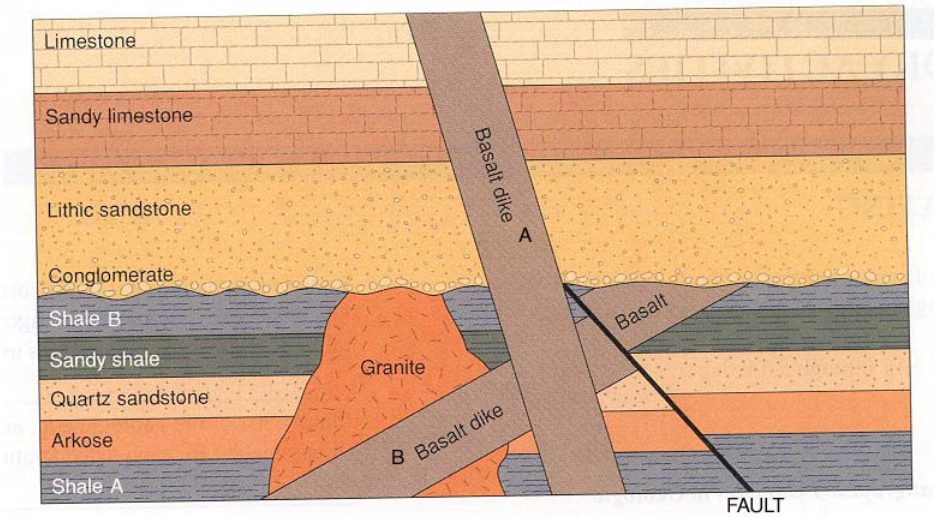

Create a stratigraphy for each cross-section (list each feature in order from youngest on top to oldest on bottom). Include all beds, faults, and unconformities (appear as irregular, wavy lines). IDENTIFY unconformities (as a disconformity, nonconformity, or angular unconformity). Don't forget the surface of the entire section is usually an unconformity!

YOUNGEST

OLDEST

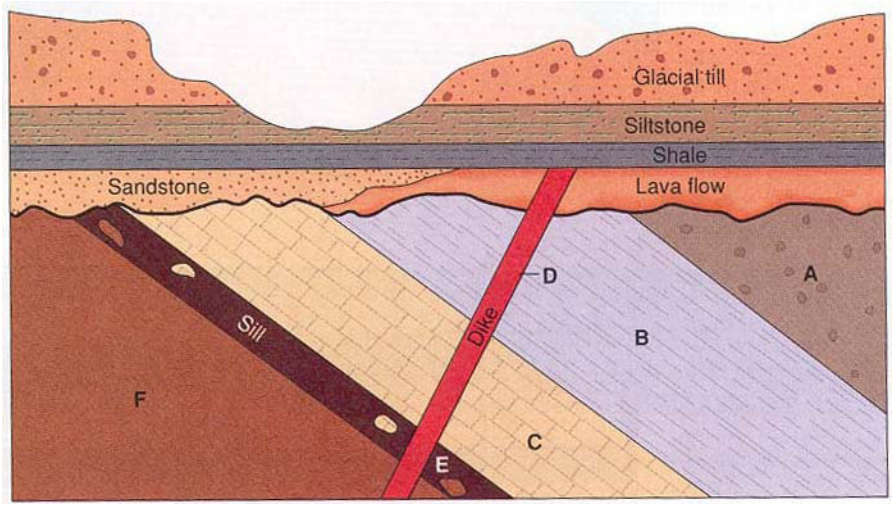

YOUNGEST

Sill contains inclusions of bed F and C. A, B, C, and F are all sedimentary rocks. D is a basalt dike.

OLDEST

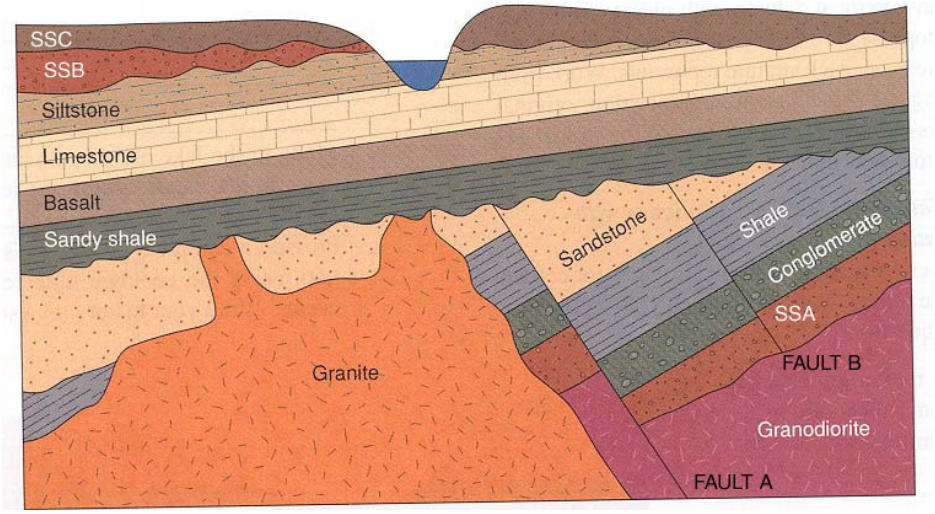

YOUNGEST

SSA, SSB, and SSC are all sandstone beds.

OLDEST